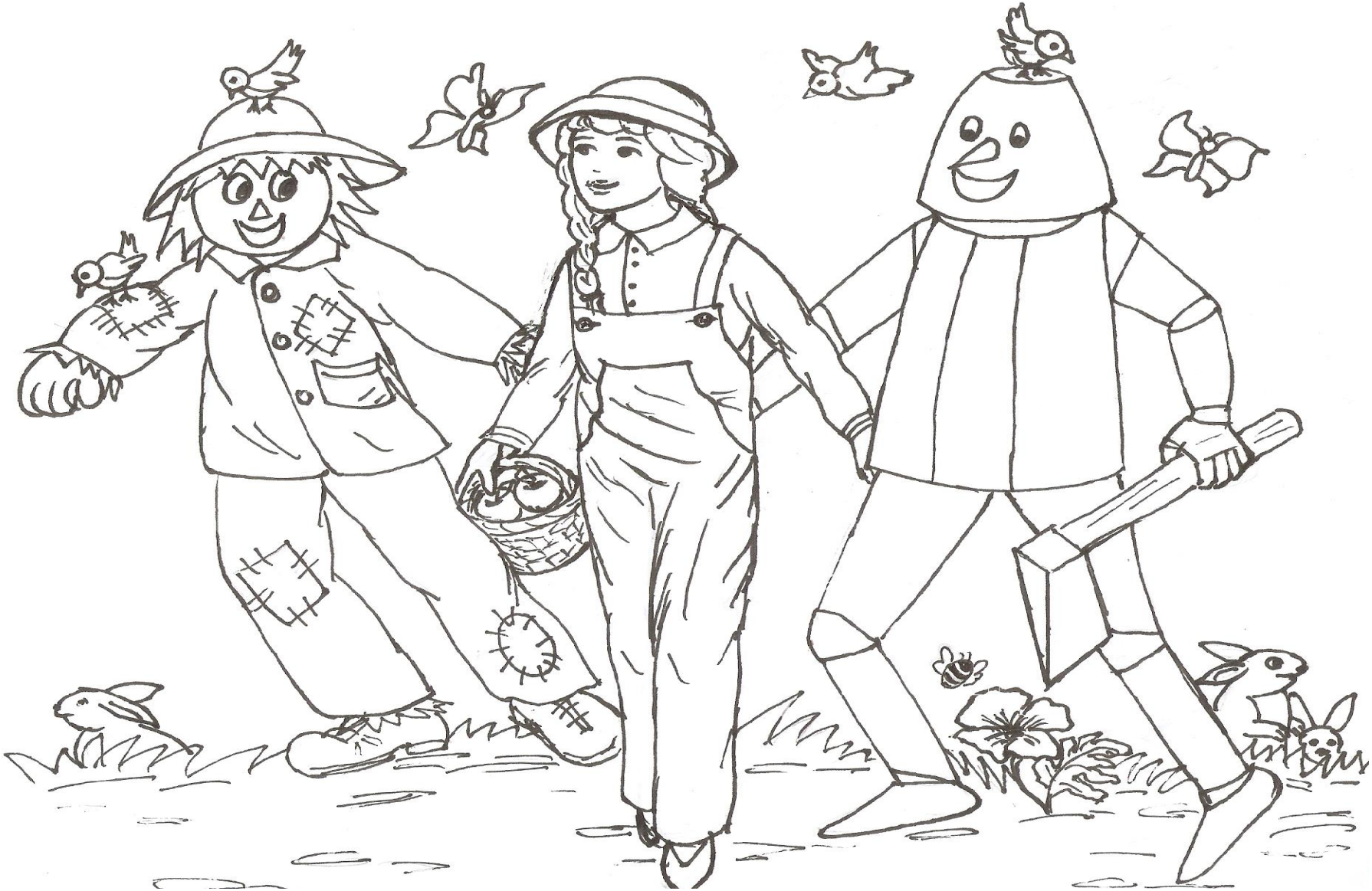

Μέτρησε και γράψε πόσα βλέπεις στην εικόνα

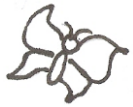	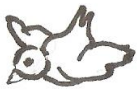	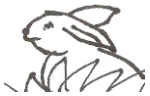	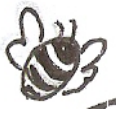	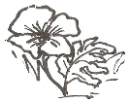	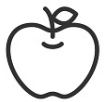

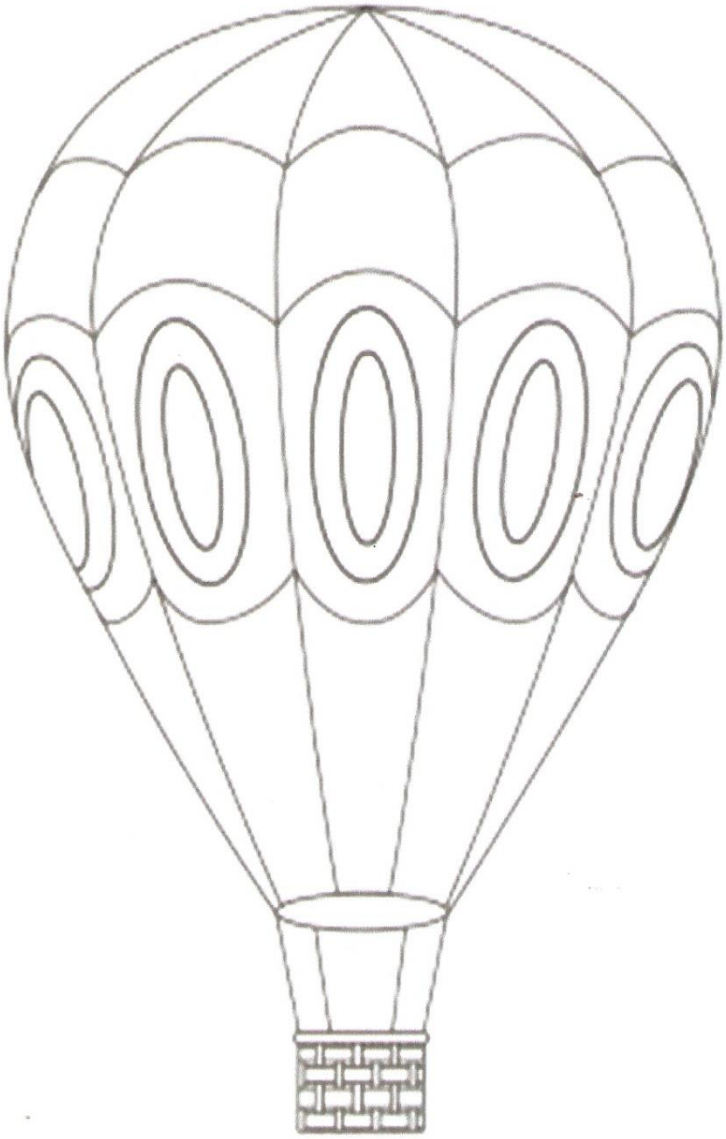

αερόστατο

Α α

Χρωμάτισε ό,τι αρχίζει από Α α

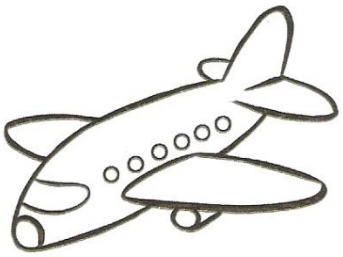

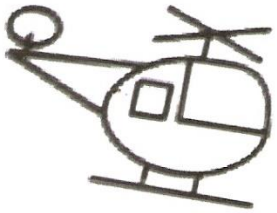

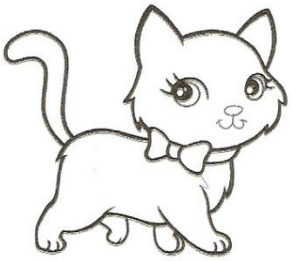

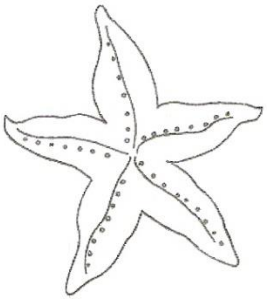

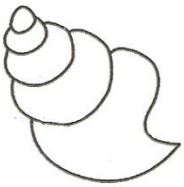

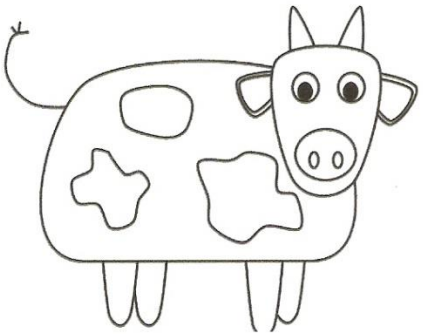

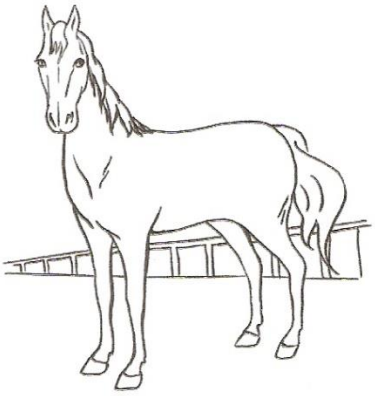

Γράψε το α όπου λείπει

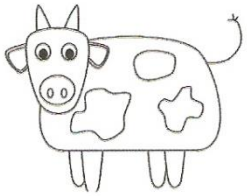

γελ΄δ_

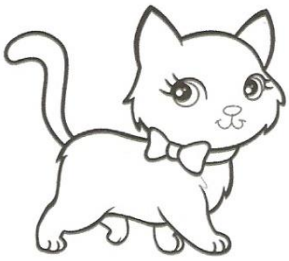

γ_΄τ_

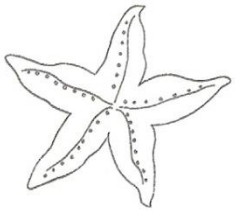

_στερί_ς

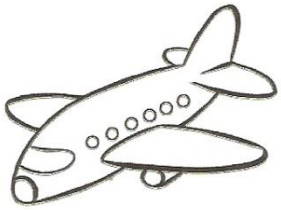

εροπλ΄νο

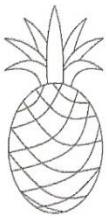

_ν_ν_΄ς